**Εισαγωγή στα κλάσματα**

**Όνομα:……**

1. **Χρωμάτισε όσο λέει το κλάσμα**

| | |
|---|---|
| 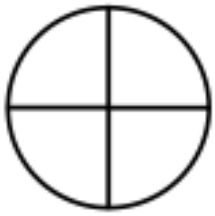 $\frac{1}{4}$ | 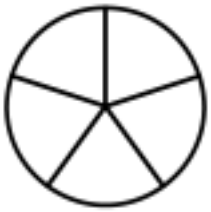 $\frac{2}{5}$ |
| 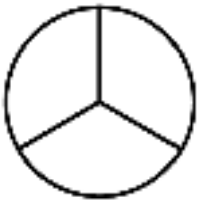 $\frac{1}{3}$ | 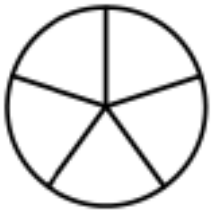 $\frac{1}{5}$ |
| 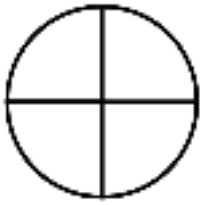 $\frac{2}{4}$ | 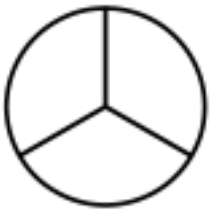 $\frac{2}{3}$ |
| 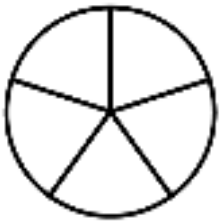 $\frac{3}{5}$ | 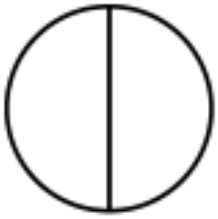 $\frac{1}{2}$ |
| 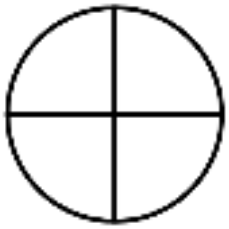 $\frac{3}{4}$ | 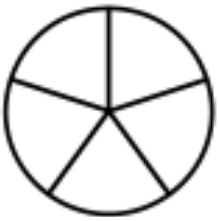 $\frac{4}{5}$ |

**2.**

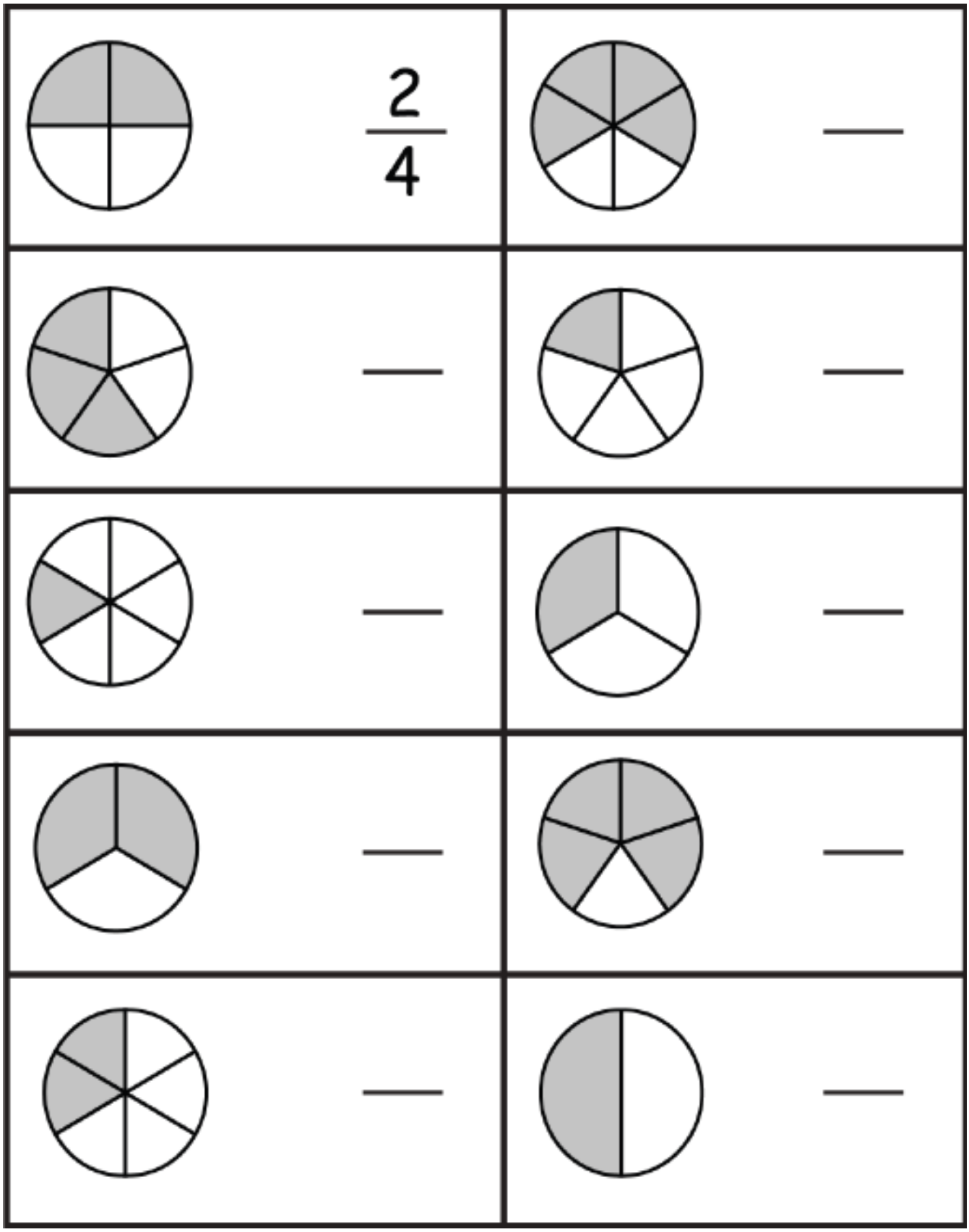

**Γράψε το κλάσμα δίπλα από κάθε εικόνα**